Name: _____ Class: _____ Date: _____

Worksheet 6

Making Number Patterns

1

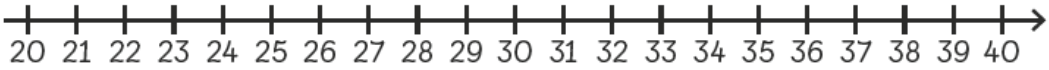

Write the missing numbers.

21	22	23	24	25	26	27	28	29	30
31	32	33	34	35	36	37	38	39	40

(a) ☐ is 1 more than 26.

(b) ☐ is 2 more than 29.

(c) ☐ is 1 less than 25.

(d) ☐ is 2 less than 27.

2 Complete the number patterns.

(a) 28, 29, 30, 31, 32, ☐, ☐

(b) 32, ☐, 30, 29, 28, 27, ☐

(c) 38, 36, 34, 32, 30, ☐, ☐

(d) ☐, 24, 26, 28, 30, ☐, 34

Copyright © 2014 Maths — No Problem! and produced in collaboration with Shing Lee Publishers Pte Ltd.